# Practice Problem Set #4

CSC 261/461 (Database Systems), Spring 2018,
University of Rochester
02/22/2017

## Problem 1

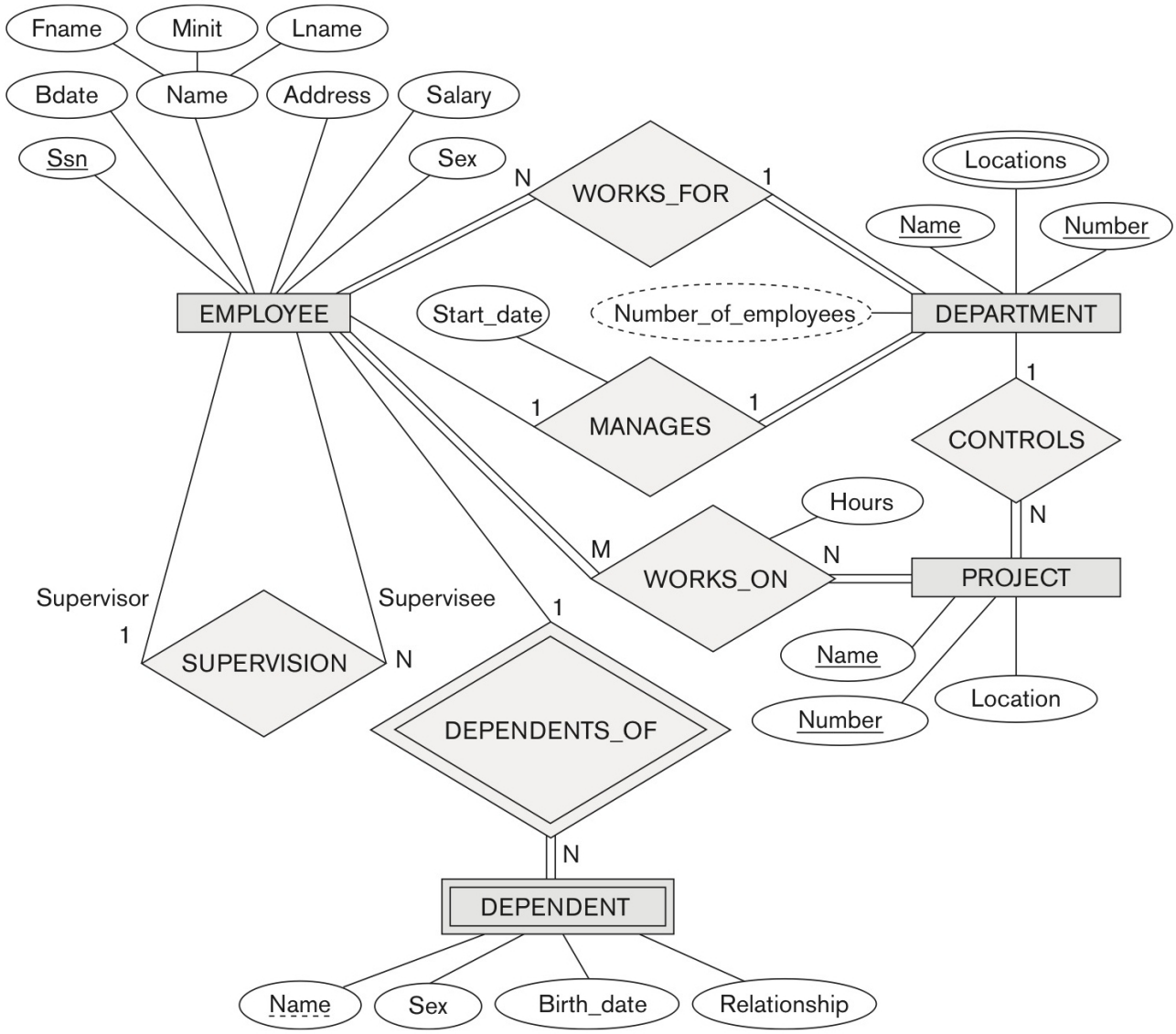

Figure 1: ER diagram for Company Database

Convert the following ER diagram into a relational database schema

## Solution:

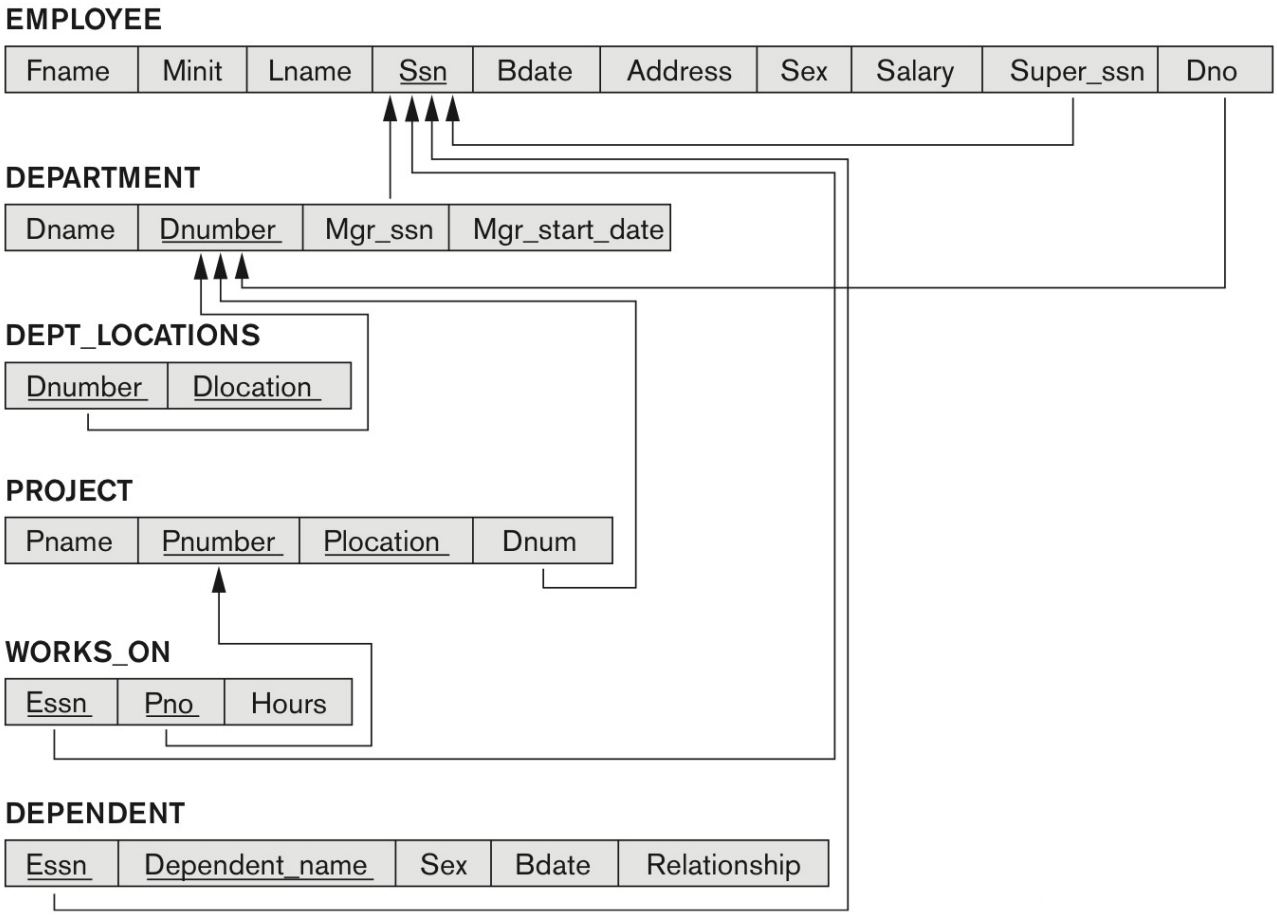

Figure 2: Database schema for Company

Follow the steps of the algorithm for ER-to-relational mapping (Chapter 9)

## Problem 2

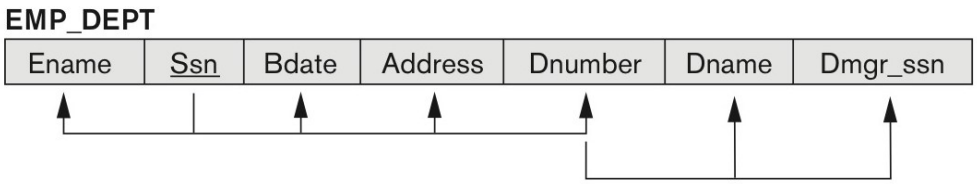

Figure 3: Emp_dept relation

Consider figure 3. Show scenarios where insertion, deletion, and modification anomalies may be present in the relation.

## Solution:

- Insertion anomalies
  Two scenarios:
  a) We must include correct attribute values for the department for each employee while inserting.
  b) It is difficult to insert a new department that has no employee as yet.

- Deletion anomalies:
  If we delete all the employees who were working for a particular department, the information concerning the department is lost.

- Modification anomalies:
  If we update one of the attributes of a particular department, say Dname for a particular employee without doing so for all the employees who work in the same department, the database will be inconsistent.

Note: Read section 14.1.2 for further details.

## Problem 3

Prove Armstrong's axioms (reflexive rule, augmentation rule, and transitive rule).

## Solution:

Please refer Section 15.1.1 of the textbook (page 507)

## Problem 4

Consider a schema with attributes X=A,B,C,D,E,F,G,H . Determine $\{A, B, F\}^+$, the closure of {A, B, F}. The following FDs are provided:

$$A, C \rightarrow D$$
$$D, H, G \rightarrow E$$
$$A, B \rightarrow G$$
$$F, B, G \rightarrow C$$

## Solution:

{A,B,C,D,F,G}