Graph Algorithms (part 3 of CSC 282),

http://www.cs.rochester.edu/~stefanko/Teaching/08CS282

1 Schedule

The problem sessions are in CSB 601 on each Monday, 8pm.

Part 1 of he homework is **due Oct 16, 2008**.
Part 2 of he homework is **due Oct 21, 2008**.
The **QUIZ** will be on **Thursday, Oct. 23**.

2 List of algorithms covered in the class

(B-basic, I-intermediate, A-advanced):

B: DFS, BFS (p.85, DSV; p.105, DSV).
B: Topological sort (p.90, DSV).
A: Strongly connected components (p.91, DSV).
B: Dijkstra's algorithm (p.108, DSV).
I: Bellman-Ford algorithm (p.117, DSV).
A: Floyd-Warshall algorithm (p.173, DSV).
B: Prim's algorithm (p.137, DSV) (a.k.a., Borůvka's algorithm).
I: Kruskal's algorithm (p.131, DSV).
I: Union-find (p.132, DSV).
A: Maximum matching in bipartite graphs (handout).
A: Maximum-weight matching in bipartite graphs (handout).

3 Basic material

Important concepts, problems, theorems, and algorithms:

- Graph, directed graph, representing graphs (adjacency list representation, adjacency matrix).
- Connected component, strongly connected component.
- Topological sorting.
- Shortest path.
- Minimum spanning tree.

Testing method:

- Trace BFS and DFS algorithms.
- Given a drawing of graph give its adjacency matrix and/or adjacency lists representation.
- Given an adjacency matrix of a graph, draw the graph.
- Given a directed graph, find its strongly connected components.
- Given a directed acyclic graph (DAG), find a topological sorting of the graph.
- Given a weighted graph and two vertices u, v, find a shortest path from u to v. The question could (but doesn't have to) ask you to trace Dijkstra's algorithm.
- Given a weighted graph, find the minimum spanning tree of the graph. The question could (but doesn't have to) ask you to trace Kruskal's algorithm.

Example test problems (homework):

1.1

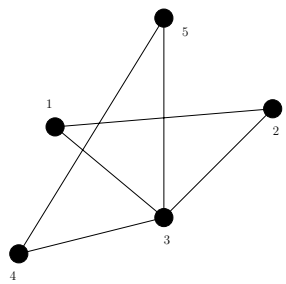

(**due Oct 16, 2008**) Give the adjacency matrix representation and the adjacency lists representation of the following graph:

1.2 (**due Oct 16, 2008**) Draw the graph with the following adjacency matrix:

$$\begin{pmatrix} 0 & 1 & 0 & 0 & 1 \\ 1 & 0 & 1 & 1 & 0 \\ 0 & 1 & 0 & 1 & 1 \\ 0 & 1 & 1 & 0 & 0 \\ 1 & 0 & 1 & 0 & 0 \end{pmatrix}$$

1.3

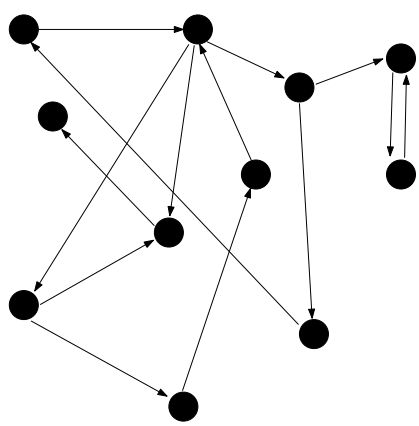

(**due Oct 16, 2008**) Find the strongly connected components of the following graph:

1.4 (**due Oct 16, 2008**) Find a topological sorting of the following directed acyclic graph $G = (V, E)$ where

$$V = \{1, 2, 3, 4, 5, 6, 7, 8, 9, 10\},$$

and

$$E = \{(7, 9), (9, 8), (6, 8), (10, 6), (2, 3), (3, 6), (1, 3), (4, 10), (5, 2), (7, 5)\}.$$

1.5

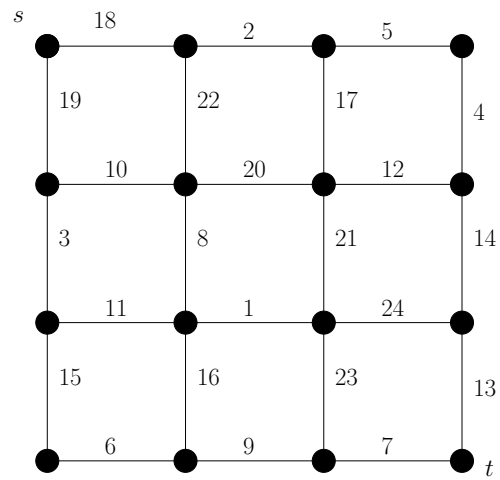

(**due Oct 16, 2008**) Find the shortest $s - t$ path in the following graph:

Use Dijkstra's algorithm. Show the content of the `dist` array after each step.

1.6

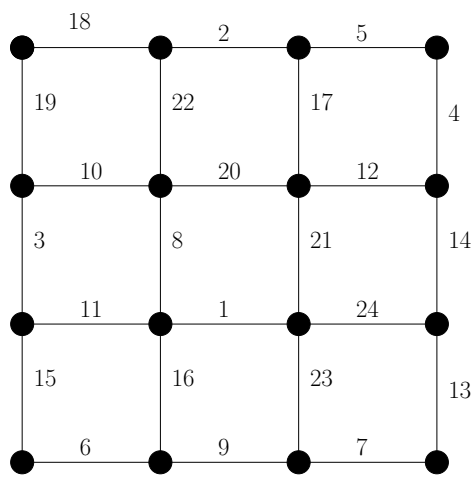

(**due Oct 16, 2008**) Find the minimum spanning tree of the following graph:

4 Additional homework

1.7 (**due Oct 16, 2008**) Let $G = (V, E)$ be a digraph given in the adjacency-list representation (i. e., for each vertex $v \in V$ we have a (linked) list of out-neighbors of v).

1. Write pseudocode for a procedure which outputs an adjacency-list representation of the reverse digraph (i. e., G with each edge reversed). The procedure should run in time $O(|V| + |E|)$.
2. Write pseudocode for a procedure which outputs the adjacency-list representation of G in which the out-neighbors of each vertex are listed in the increasing order. The procedure should run in time $O(|V| + |E|)$.
3. Write pseudocode for a procedure which checks if G is undirected (i. e., the reverse of every $e \in E$ is also in E). The procedure should run in time $O(|V| + |E|)$.

Definitions needed for problems 1.9 and 1.10 below:

Let $G = (V, E)$ be an undirected graph. A *matching* of G is a set of edges $E' \subseteq E$ such that every vertex of G is in *at most one* edge of E'. A *perfect matching* of G is a set of edges $E' \subseteq E$ such that every vertex of G is in *exactly one* edge of E'. A matching E' of $G = (V, E)$ is *maximal* if there does not exist $e \in E \setminus E'$ such that $E' \cup \{e\}$ is a matching. A matching E' of $G = (V, E)$ is *maximum* if it has the largest cardinality (that is, the number of elements) among the matchings of G. To understand the definitions, try to answer the following two questions (do not turn in):

- Is every maximum matching maximal matching?
- Is every maximal matching maximum matching?

Let $G = (V, E, w)$ be an undirected graph. Let $E' \subseteq E$ be a matching of G. The weight of E' is

$$\sum_{e \in E'} w(e).$$

We will consider the following two problems:
MAX-WEIGHT MATCHING:
INPUT: weighted graph $G = (V, E, w)$
OUTPUT: a matching $E' \subseteq E$ of G with maximum weight.

MAX-WEIGHT PERFECT MATCHING:
INPUT: weighted graph $G = (V, E, w)$
OUTPUT: a perfect matching $E' \subseteq E$ of G with maximum weight.

1.8 (**due Oct 16, 2008**) Consider the following algorithm to find a <u>maximal</u> matching of a given input graph $G = (V, E)$:

- $E' \leftarrow \{\}$; $V' \leftarrow \{\}$;
- For each edge $\{u, v\} \in E$ do
  - if $u \notin V'$ and $v \notin V'$ then $E' \leftarrow E' \cup \{\{u, v\}\}$; $V' \leftarrow V' \cup \{u, v\}$

Give an example of a graph for which the algorithm does not find a <u>maximum</u> matching. (The algorithm is little underspecified — it does not specify the order in which the edges are considered. You can pick any order.)

1.9 (**due Oct 16, 2008**) Suppose that you have an algorithm (let's call it A) which solves the MAX-WEIGHT MATCHING problem on any weighed graph $G = (V, E, w)$ in time $O(E + V)$. Show how you can use algorithm A to solve the MAX-WEIGHT PERFECT MATCHING problem in time $O(E + V)$. (HINT: consider the weighted graph $G' = (V, E, w')$ where $w(e) = w'(e) + C$ where C is some large number.)

1.10 (**due Oct 21, 2008**)[**BONUS PROBLEM**] Suppose that you have an algorithm (let's call it B) which solves the MAX-WEIGHT PERFECT MATCHING problem on any weighed graph $G = (V, E, w)$ in time $O(E + V)$. Show how you can use the algorithm B to solve the MAX-WEIGHT MATCHING problem in time $O(E + V)$.

1.11 (**due Oct 21, 2008**)[**BONUS PROBLEM**] The *max-weight* of a spanning tree T is the maximum weight of an edge of T. A *min-max-weight spanning tree* is a spanning tree with the minimum max-weight. Give $O(E + V)$ algorithm which finds min-max-weight spanning tree of a given input graph G.

5 Additional problems from the book

Try to solve the following problems. A few of them <u>will be</u> on the quiz. We will go over the ones that you choose in the problem sessions.

- 3.1, 3.2, 3.3, 3.4, 3.6, 3.7, 3.8, 3.9, 3.11, 3.12, 3.13, 3.15, 3.18, 3.19, 3.21, 3.22, 3.23, 3.24, 3.25, 3.26, 3.27,

- 4.1, 4.2, 4.3, 4.4, 4.5, 4.7, 4.8, 4.10, 4.11, 4.13, 4.15, 4.17, 4.18, 4.19, 4.20, 4.21,
- 5.1, 5.2, 5.3, 5.7.